1 PATTERNS IN MATHEMATICS

0674CH01

1.1 What is Mathematics?

Mathematics is, in large part, the search for patterns, and for the explanations as to why those patterns exist.

Such patterns indeed exist all around us—in nature, in our homes and schools, and in the motion of the sun, moon, and stars. They occur in everything that we do and see, from shopping and cooking, to throwing a ball and playing games, to understanding weather patterns and using technology.

The search for patterns and their explanations can be a fun and creative endeavour. It is for this reason that mathematicians think of mathematics both as an art and as a science. This year, we hope that you will get a chance to see the creativity and artistry involved in discovering and understanding mathematical patterns.

It is important to keep in mind that mathematics aims to not just find out what patterns exist, but also the explanations for why they exist. Such explanations can often then be used in applications well beyond the context in which they were discovered, which can then help to propel humanity forward.

© NCERT not to be republished

For example, the understanding of patterns in the motion of stars, planets, and their satellites led humankind to develop the theory of gravitation, allowing us to launch our own satellites and send rockets to the Moon and to Mars; similarly, understanding patterns in genomes has helped in diagnosing and curing diseases—among thousands of other such examples.

Figure it Out

Math Talk

1. Can you think of other examples where mathematics helps us in our everyday lives?
2. How has mathematics helped propel humanity forward? (You might think of examples involving: carrying out scientific experiments; running our economy and democracy; building bridges, houses or other complex structures; making TVs, mobile phones, computers, bicycles, trains, cars, planes, calendars, clocks, etc.)

1.2 Patterns in Numbers

Among the most basic patterns that occur in mathematics are **patterns of numbers**, particularly patterns of whole numbers:

$$0, 1, 2, 3, 4, \ldots$$

The branch of Mathematics that studies patterns in whole numbers is called **number theory**.

Number sequences are the most basic and among the most fascinating types of patterns that mathematicians study.

Table 1 shows some key number sequences that are studied in Mathematics.

© NCERT not to be republished

Table 1 Examples of number sequences

1, 1, 1, 1, 1, 1, 1, ...	(All 1's)
1, 2, 3, 4, 5, 6, 7, ...	(Counting numbers)
1, 3, 5, 7, 9, 11, 13, ...	(Odd numbers)
2, 4, 6, 8, 10, 12, 14, ...	(Even numbers)
1, 3, 6, 10, 15, 21, 28, ...	(Triangular numbers)
1, 4, 9, 16, 25, 36, 49, ...	(Squares)
1, 8, 27, 64, 125, 216, ...	(Cubes)
1, 2, 3, 5, 8, 13, 21, ...	(Virahānka numbers)
1, 2, 4, 8, 16, 32, 64, ...	(Powers of 2)
1, 3, 9, 27, 81, 243, 729, ...	(Powers of 3)

Figure it Out

Math Talk

1. Can you recognize the pattern in each of the sequences in Table 1?
2. Rewrite each sequence of Table 1 in your notebook, along with the next three numbers in each sequence! After each sequence, write in your own words what is the rule for forming the numbers in the sequence.

1.3 Visualising Number Sequences

Many number sequences can be visualised using pictures. Visualising mathematical objects through pictures or diagrams can be a very fruitful way to understand mathematical patterns and concepts.

Let us represent the first seven sequences in Table 1 using the following pictures.

© NCERT not to be republished

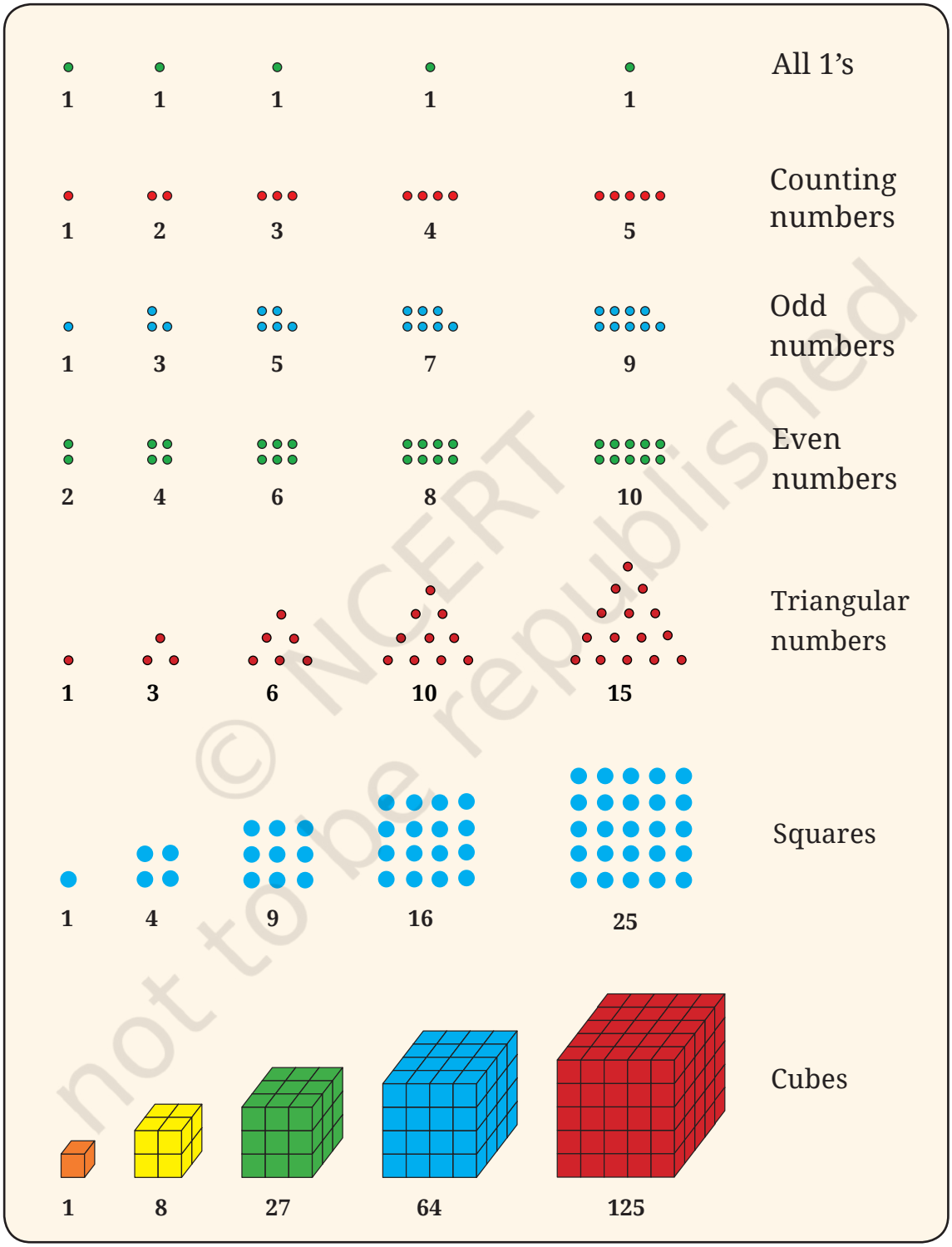

Table 2 Pictorial representation of some number sequences

© NCERT not to be republished

Figure it Out

Math Talk

1. Copy the pictorial representations of the number sequences in Table 2 in your notebook, and draw the next picture for each sequence!
2. Why are 1, 3, 6, 10, 15, ... called **triangular numbers**? Why are 1, 4, 9, 16, 25, ... called **square numbers** or **squares**? Why are 1, 8, 27, 64, 125, ... called **cubes**?
3. You will have noticed that 36 is both a triangular number and a square number! That is, 36 dots can be arranged perfectly both in a triangle and in a square. Make pictures in your notebook illustrating this!

   This shows that the same number can be represented differently, and play different roles, depending on the context. Try representing some other numbers pictorially in different ways!
4.

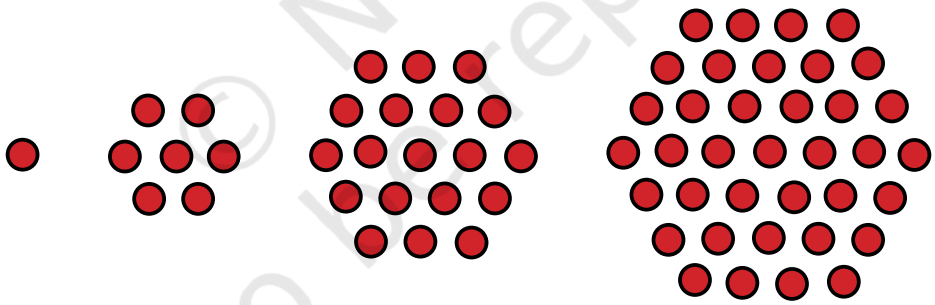

What would you call the following sequence of numbers?

1 **7** **19** **37**

   That's right, they are called **hexagonal numbers**! Draw these in your notebook. What is the next number in the sequence?
5. Can you think of pictorial ways to visualise the sequence of Powers of 2? Powers of 3?

© NCERT not to be republished

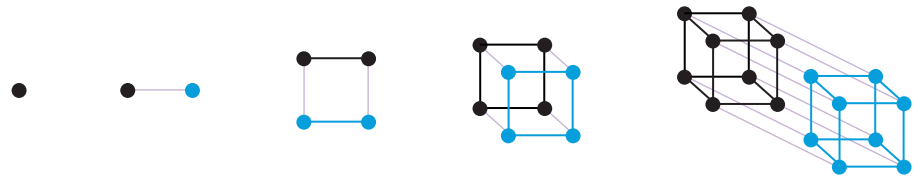

Here is one possible way of thinking about Powers of 2:

1 **2** **4** **8** **16**

1.4 Relations among Number Sequences

Sometimes, number sequences can be related to each other in surprising ways.

Example: What happens when we start adding up odd numbers?

$1 = 1$
$1 + 3 = 4$
$1 + 3 + 5 = 9$
$1 + 3 + 5 + 7 = 16$
$1 + 3 + 5 + 7 + 9 = 25$
$1 + 3 + 5 + 7 + 9 + 11 = 36$
$\vdots$

This is a really beautiful pattern!

Why does this happen? Do you think it will happen forever?

The answer is that the pattern does happen forever. But why? As mentioned earlier, the reason why the pattern happens is just as important and exciting as the pattern itself.

A picture can explain it

Visualising with a picture can help explain the phenomenon. Recall that square numbers are made by counting the number of dots in a square grid.

How can we partition the dots in a square grid into odd numbers of dots: 1, 3, 5, 7,... ?

Math Talk

Think about it for a moment before reading further!

© NCERT not to be republished

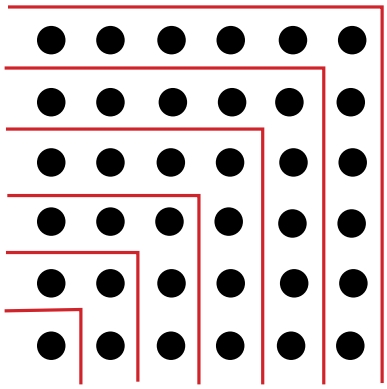

Here is how it can be done:

This picture now makes it evident that

$$1 + 3 + 5 + 7 + 9 + 11 = 36.$$

Because such a picture can be made for a square of any size, this explains why adding up odd numbers gives square numbers.

By drawing a similar picture, can you say what is the sum of the first 10 odd numbers?

Now by imagining a similar picture, or by drawing it partially, as needed, can you say what is the sum of the first 100 odd numbers?

Another example of such a relation between sequences: Adding up and down

Let us look at the following pattern:

$$1 = 1$$
$$1 + 2 + 1 = 4$$
$$1 + 2 + 3 + 2 + 1 = 9$$
$$1 + 2 + 3 + 4 + 3 + 2 + 1 = 16$$
$$1 + 2 + 3 + 4 + 5 + 4 + 3 + 2 + 1 = 25$$
$$1 + 2 + 3 + 4 + 5 + 6 + 5 + 4 + 3 + 2 + 1 = 36$$
$$\vdots$$

This seems to be giving yet another way of getting the square numbers—by adding the counting numbers up and then down!

© NCERT not to be republished

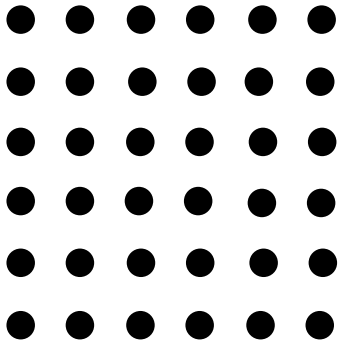

Figure it Out

Can you find a similar pictorial explanation?

Try This

1. Can you find a similar pictorial explanation for why adding counting numbers up and down, i.e., 1, 1 + 2 + 1, 1 + 2 + 3 + 2 + 1, ..., gives square numbers?
2. By imagining a large version of your picture, or drawing it partially, as needed, can you see what will be tha value of 1 + 2 + 3 + ··· + 99 + 100 + 99 + ··· + 3 + 2 + 1?
3. Which sequence do you get when you start to add the All 1's sequence up? What sequence do you get when you add the All 1's sequence up and down?
4. Which sequence do you get when you start to add the Counting numbers up? Can you give a smaller pictorial explanation?
5. What happens when you add up pairs of consecutive triangular numbers? That is, take 1 + 3, 3 + 6, 6 + 10, 10 + 15, ... ? Which sequence do you get? Why? Can you explain it with a picture?
6. What happens when you start to add up powers of 2 starting with 1, i.e., take 1, 1 + 2, 1 + 2 + 4, 1 + 2 + 4 + 8, ... ? Now add 1 to each of these numbers—what numbers do you get? Why does this happen?

© NCERT not to be republished

7.

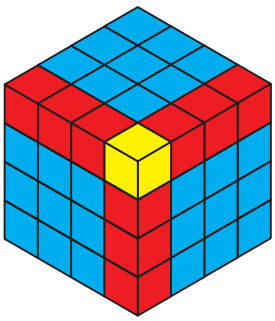

What happens when you multiply the triangular numbers by 6 and add 1? Which sequence do you get? Can you explain it with a picture?
8.

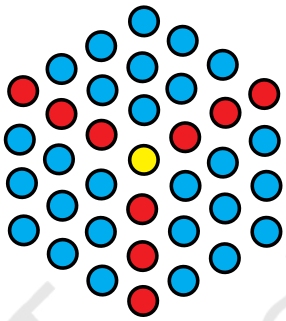

What happens when you start to add up hexagonal numbers, i.e., take 1, 1 + 7, 1 + 7 + 19, 1 + 7 + 19 + 37, ... ? Which sequence do you get? Can you explain it using a picture of a cube?

9. Find your own patterns or relations in and among the sequences in Table 1. Can you explain why they happen with a picture or otherwise?

1.5 Patterns in Shapes

Other important and basic patterns that occur in Mathematics are **patterns of shapes**. These shapes may be in one, two, or three dimensions (1D, 2D, or 3D)—or in even more dimensions. The branch of Mathematics that studies patterns in shapes is called **geometry**.

Shape sequences are one important type of shape pattern that mathematicians study. Table 3 shows a few key shape sequences that are studied in Mathematics.

© NCERT not to be republished

Table 3 Examples of shape sequences

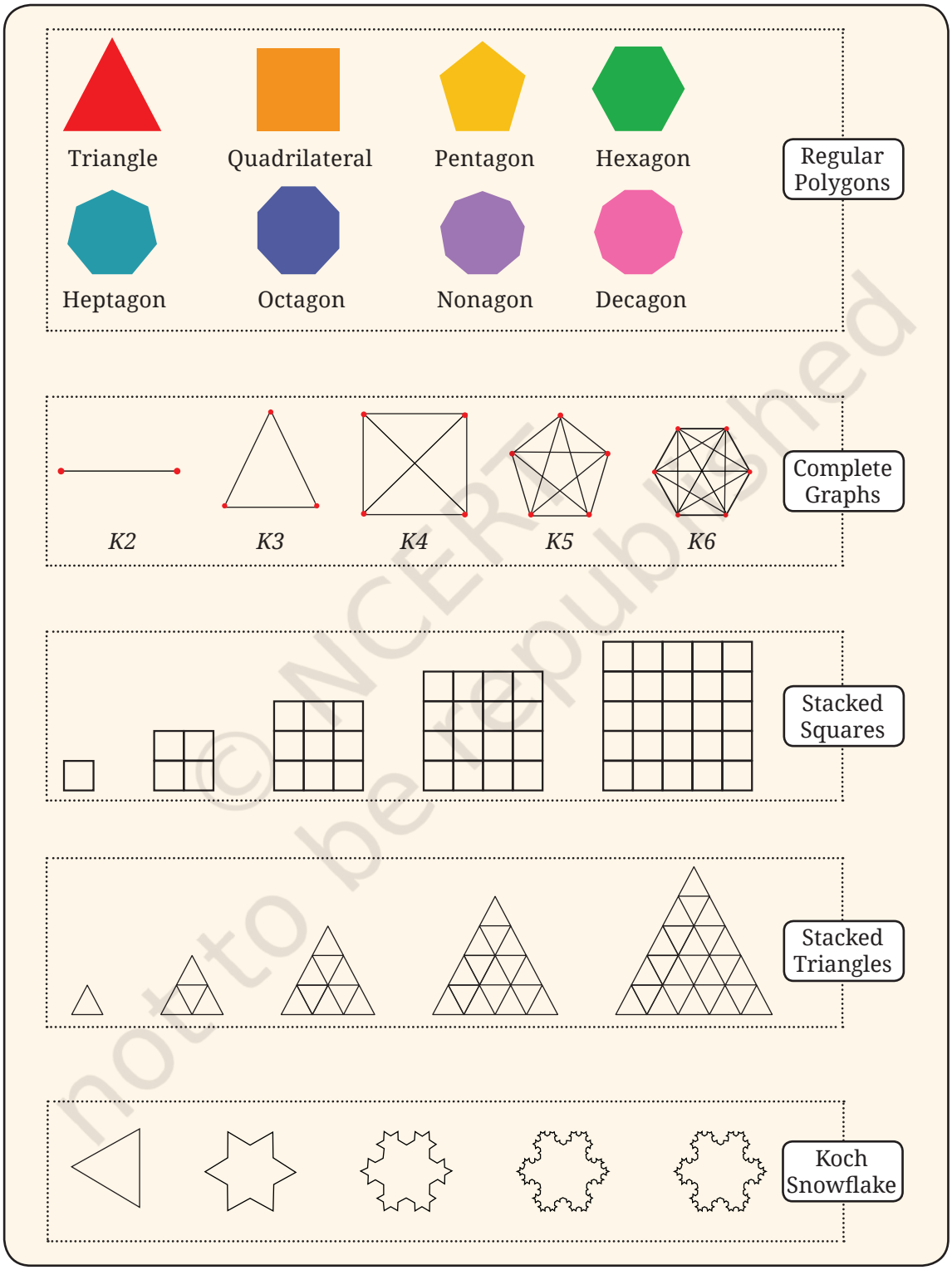

© NCERT not to be republished

Figure it Out

Math Talk

1. Can you recognise the pattern in each of the sequences in Table 3?
2. Try and redraw each sequence in Table 3 in your notebook. Can you draw the next shape in each sequence? Why or why not? After each sequence, describe in your own words what is the rule or pattern for forming the shapes in the sequence.

1.6 Relation to Number Sequences

Often, shape sequences are related to number sequences in surprising ways. Such relationships can be helpful in studying and understanding both the shape sequence and the related number sequence.

Example: The number of sides in the shape sequence of Regular Polygons is given by the counting numbers starting at 3, i.e., 3, 4, 5, 6, 7, 8, 9, 10, ... That is why these shapes are called, respectively, **regular triangle**, **quadrilateral** (i.e., **square**), **pentagon**, **hexagon**, **heptagon**, **octagon**, **nonagon**, **decagon**, etc., respectively.

The word 'regular' refers to the fact that these shapes have equal-length sides and also equal 'angles' (i.e., the sides look the same and the corners also look the same). We will discuss angles in more depth in the next chapter.

The other shape sequences in Table 3 also have beautiful relationships with number sequences.

Figure it Out

Try This

1. Count the number of sides in each shape in the sequence of Regular Polygons. Which number sequence do you get? What about the number of corners in each shape in the sequence of Regular Polygons? Do you get the same number sequence? Can you explain why this happens?
2. Count the number of lines in each shape in the sequence of Complete Graphs. Which number sequence do you get? Can you explain why?

© NCERT not to be republished

Try This

3. How many little squares are there in each shape of the sequence of Stacked Squares? Which number sequence does this give? Can you explain why?
4. How many little triangles are there in each shape of the sequence of Stacked Triangles? Which number sequence does this give? Can you explain why? (*Hint*: In each shape in the sequence, how many triangles are there in each row?)
5. To get from one shape to the next shape in the Koch Snowflake sequence, one replaces each line segment '—' by a 'speed bump' ___/___. As one does this more and more times, the changes become tinier and tinier with very very small line segments. How many total line segments are there in each shape of the Koch Snowflake? What is the corresponding number sequence? (The answer is 3, 12, 48, ..., i.e. 3 times Powers of 4; this sequence is not shown in Table 1)

SUMMARY

- Mathematics may be viewed as the search for patterns and for the explanations as to why those patterns exist.
- Among the most basic patterns that occur in mathematics are **number sequences.**
- Some important examples of number sequences include the counting numbers, odd numbers, even numbers, square numbers, triangular numbers, cube numbers, Virahānka numbers, and powers of 2.
- Sometimes number sequences can be related to each other in beautiful and remarkable ways. For example, adding up the sequence of odd numbers starting with 1 gives square numbers.
- Visualizing number sequences using pictures can help to understand sequences and the relationships between them.
- **Shape sequences** are another basic type of pattern in mathematics. Some important examples of shape sequences include regular polygons, complete graphs, stacked triangles and squares, and Koch snowflake iterations. Shape sequences also exhibit many interesting relationships with number sequences.

© NCERT not to be republished