6. POPULATION

Population is an important resource of any country. The qualitative aspects of a population are important for a nation's economic and social progress. Lets study the population of Brazil and India.

India :

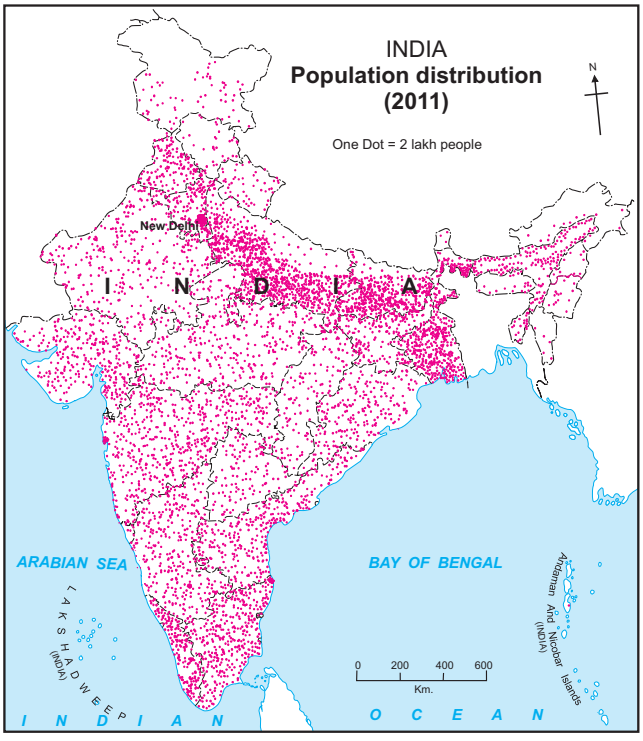

Figure 6.1 (a) : India - Distribution of Population

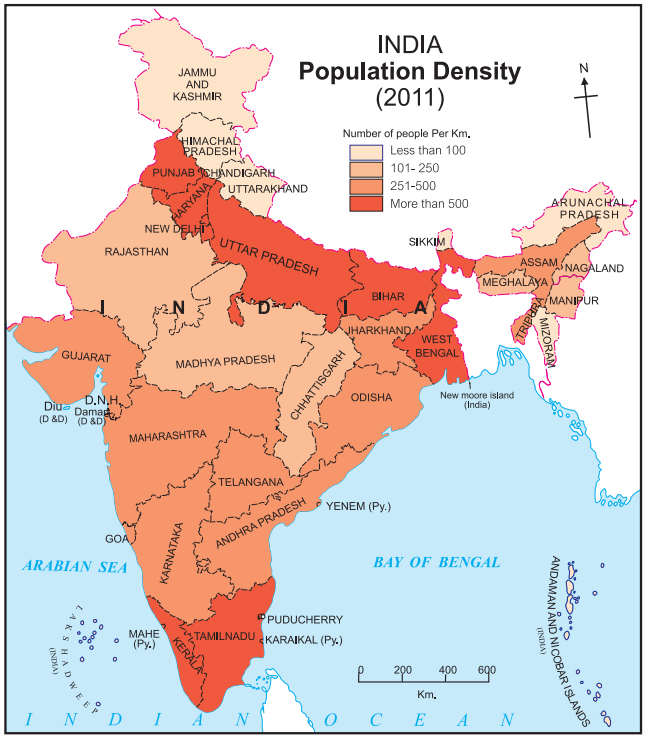

Figure 6.1 (b) : India Population Density

Study the maps in fig 6.1 a and 6.1 b and answer the questions.

- States with highest population density
- States with lowest population density
- On the basis of the maps given above, classify the distribution population in India in the following table.

Sr. No.	Pop Density (per sq. km.)	Name of the States/Union Territories
1	less than 100	
2	101 to 250	
3	251 to 500	
4	more than 501	

- Correlate the climate and physiography of India with its population distribution and write a note on it.

Geographical explanation

India's population is around 121 crores according to Census 2011. India is the second most populous country in the world. India occupies only 2.41 per cent of the land area of the world whereas it supports 17.5 % of the world's population. India's average population density is 382 persons per sq.km. as per 2011 Census.

In India, population is very unevenly distributed. Physiography and climate play an important role in the distribution of population. Due to the fertile land, plain land and availability of water, human settlements have been established in these parts for many centuries. Due to farming, industries and trade, the proportion of the population got concentrated in few places. For example, the northern plains of the country, Delhi, Kolkata, Mumbai, Pune, Bengaluru, Chennai, etc. On the contrary, in mountainous hilly regions, dry desert areas, dense forest areas, density is sparse because of inaccessibility, absence of facilities and tough life.

Brazil :

Observe figures 6.2 a and 6.2 b and answer the questions.

Make friends with maps !

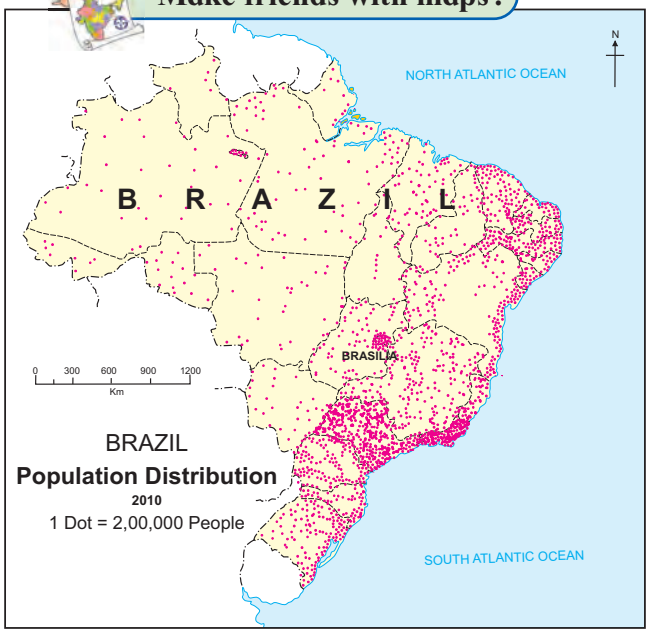

Figure : 6.2 (a) : Population Distribution in Brazil

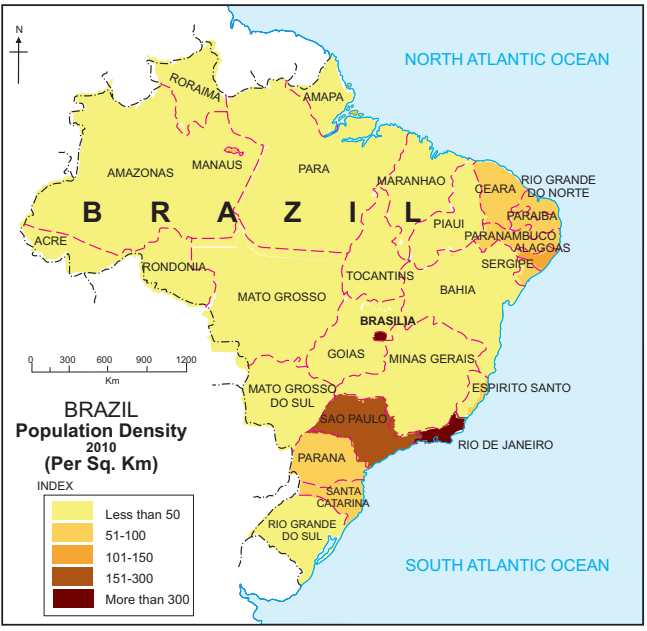

Figure : 6.2 (b) : Population density in Brazil

- In which area is population greatly concentrated?
- In which area is the distribution of population sparse?
- Prepare a note on factors responsible for the uneven distribution of population based on study of Brazil you have made so far.
- Identify the type of map showing distribution.

Geographical explanation

Brazil is the most populated country in the South American continent. With a population of around 19 crores, according to Census 2010, it ranks 5th in the world . It is also the fifth in the world with respect to area. Brazil occupies 5.6 % of world's total land and has 2.78% of world's total population. Therefore, the density of population is around 23 persons per sq.km.

The distribution of population is very uneven in Brazil. The majority of Brazilians have concentrated within 300 kilometers of the eastern coastal plain. Therefore, agriculture and industries have flourished well here. As a result, higher density of population is found here.

On the other hand, the interior in the Amazon Basin is very sparsely populated. Unfavorable climate, heavy rainfall, inaccessibility and dense forests are the barriers to development of human settlements here. Therefore, settlements occur only in few places in the Amazon basin.

The central and western part of Brazil is less populated. The density of population in the highlands of Brazil is moderate.

Use your brain power !

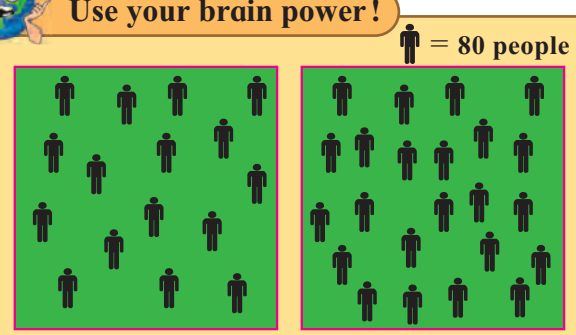

- Calculate the population density of area shown in 1sq.km. of square in 'a' and 'b' each.

POPULATON COMPOSITION :

SEX RATIO :

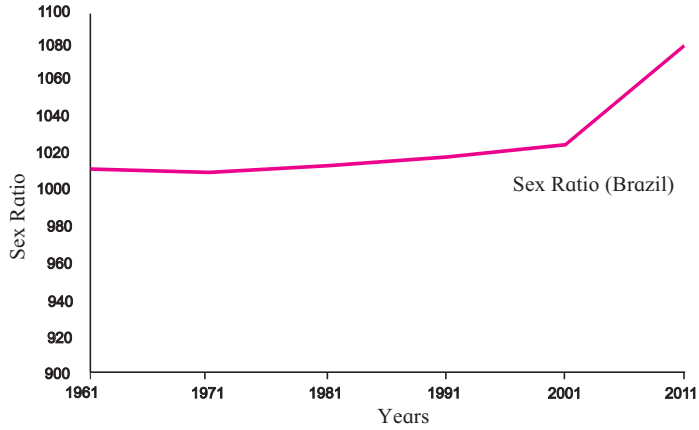

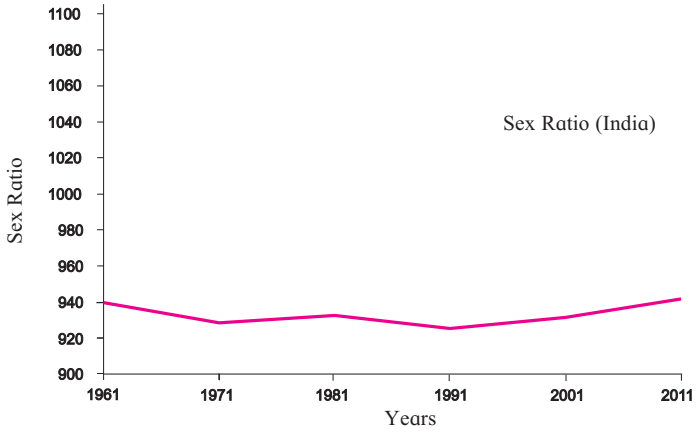

Figure 6.3

What does this graph show?

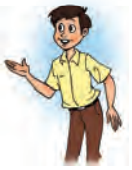

This graph shows the sex ratio of Brazil and India.

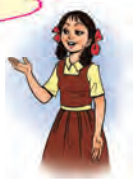

What is sex ratio?

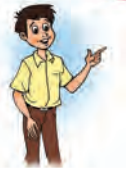

Sex ratio means the number of females per 1000 males in region.

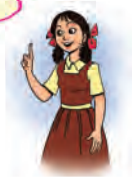

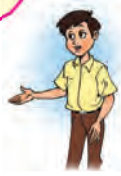

It is evident from the graph that the number of women in Brazil have always been more than men while in India they have never been more than men.

Geographical explanation

With reference to both the countries, the characteristics of population are prominently notable.

- The sex ratio of Brazil has been more than 1000 since decades.
- Considering the sex ratio of Brazil, the number of women have considerably increaesed than men since 2001.
- In India men outnumber women.
- In India we see fluctuations in the sex ratio since few decades. There has been a slight increase in the sex ratio after 1991.

Always remember –

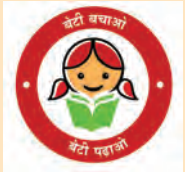

'Save Girl, Teach Girl' is the need of the hour in our country.

Give it a try.

- What could be the reasons of lower sex ratio in any region?
- In India, number of men outnumber women. Is this condition found in all the States of India? Find out!

AGE AND SEX PYRAMID :

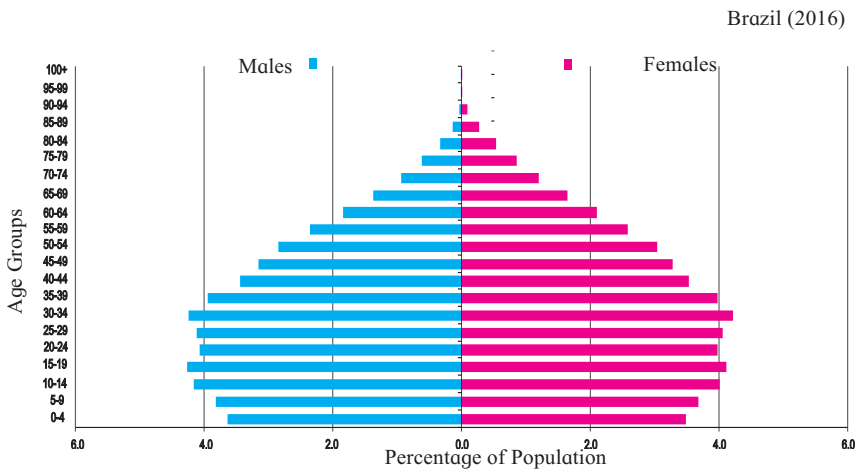

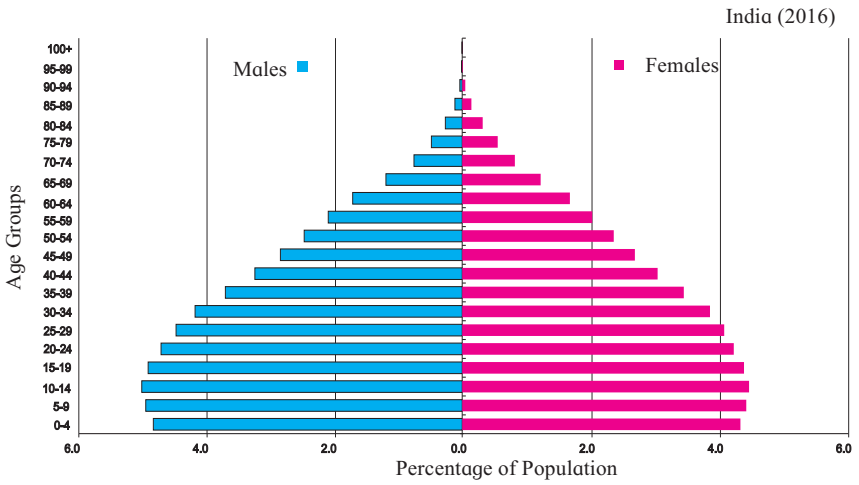

Figure 6.4

This graph looks different!

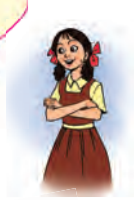

Yes, this graph shows age and sex of population. It is also known as population pyramid.

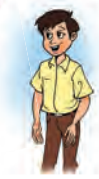

What is its use?

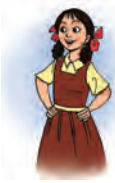

It is used to study the age and sex related aspects of a region's population

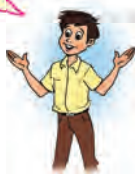

Does that mean that we can know the number or percentage of various age groups of males and females in our country?

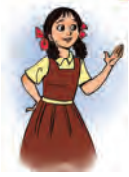

Yes, of course. This helps us to know the proportion of children, youth and the old people in our country.

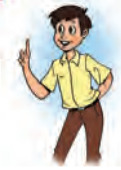

Geographical explanation

- Considering the age of population, Brazil's population is getting slowly older, but in India, the situation is different. The proportion of youth in India is more. This means India has a higher working population.

Try this.

- Using the graphs given above, find the difference between the males and females of various age groups.
- In which age group is this difference the maximum?

In this pyramid, we can see that the number of young people is more in both the countries but the proportion of children is more in India while proportion of people in the age group above 80 years is more in Brazil than in India.

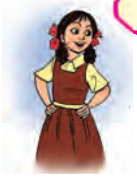

POPULATION GROWTH RATE :

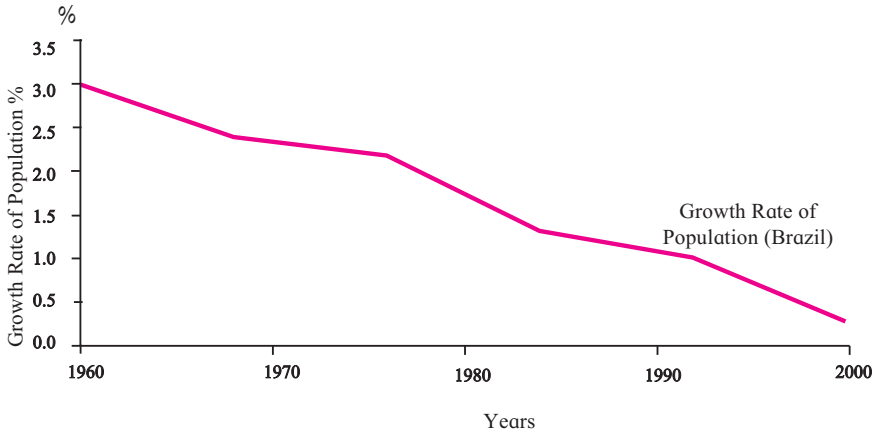

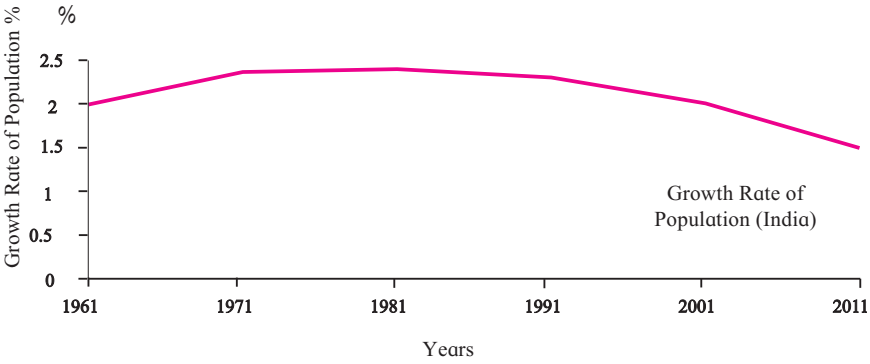

Figure 6.5

Geographical explanation

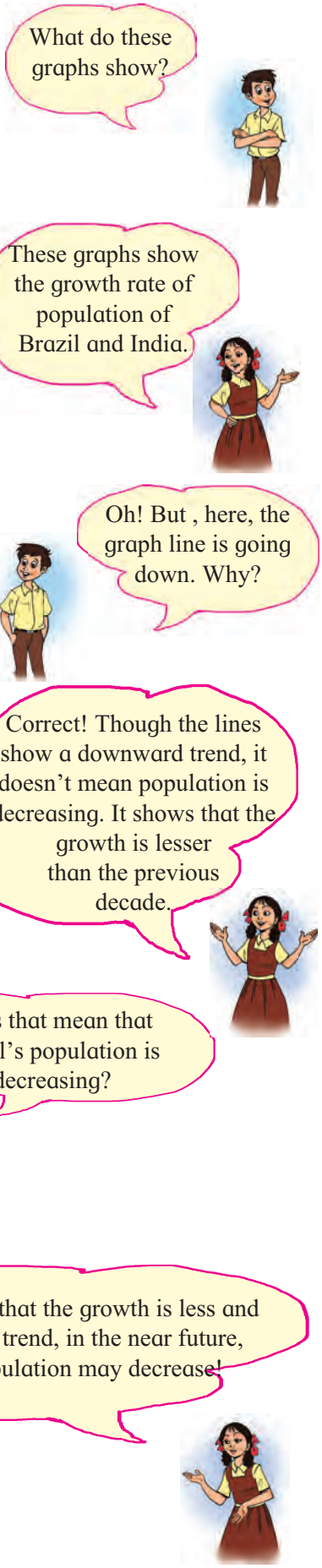

- The rate of growth of population has reduced considerably in Brazil. However, this is not the condition in India. From 2001 to 2011, India's population increased by 18.2 crores.
- India's population growth rate was higher till 1971. Then this rate stabilized. The rate of population growth is now declining; but the population is still growing.
- It is observed that in Brazil, the rate of growth is declining and Brazil's population may not increase in the next two decades.

LIFE EXPECTANCY :

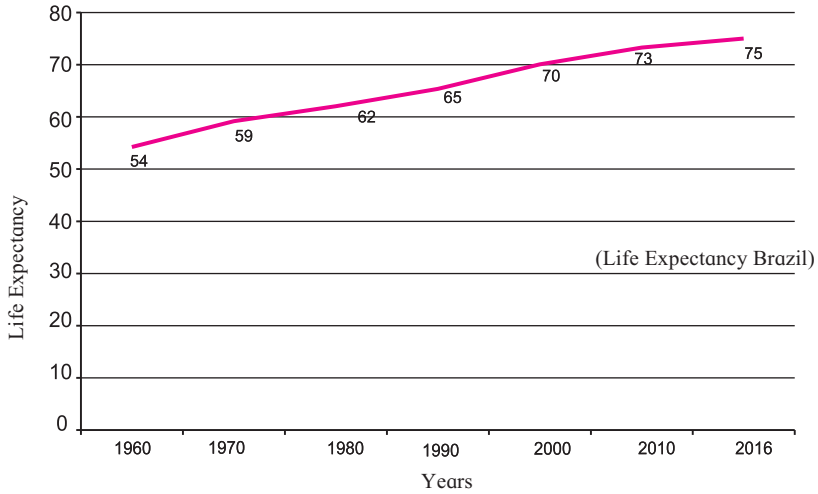

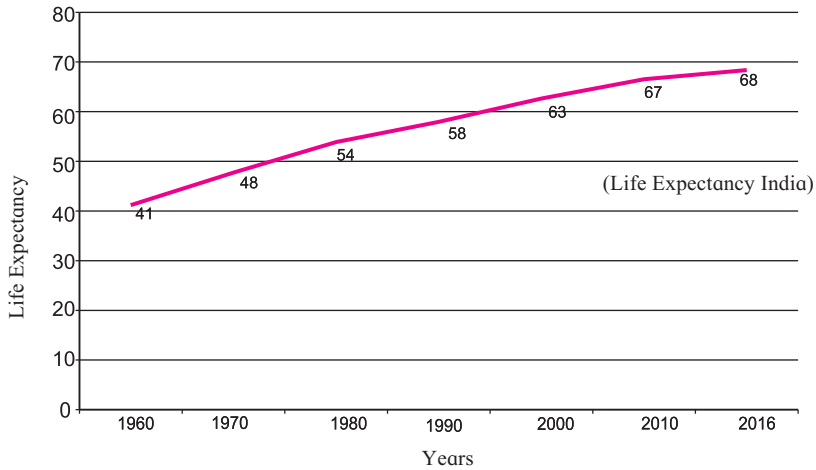

Figure 6.6

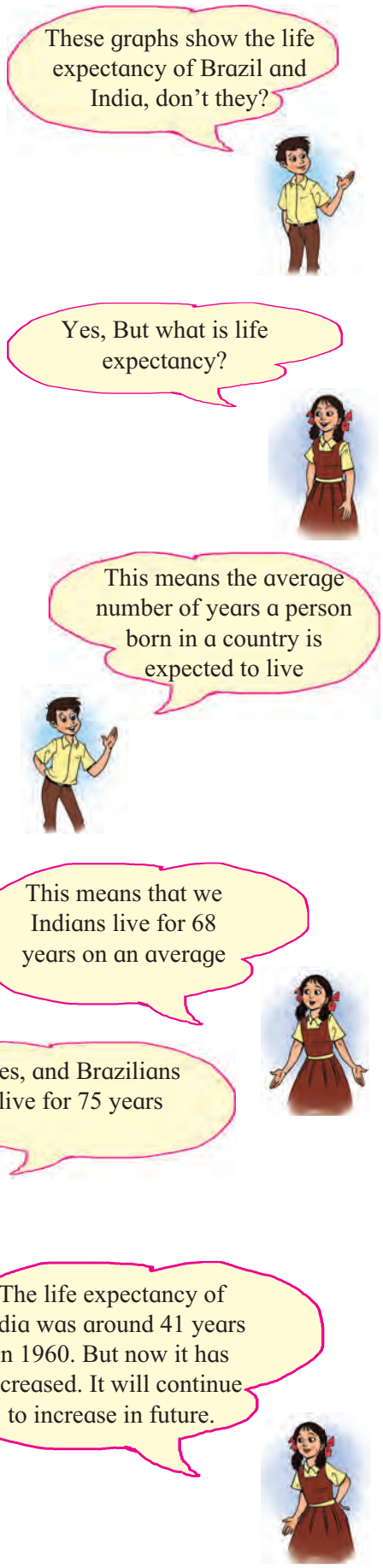

Geographical explanation

- Increase in life expectancy is an indicator of development of that society. Improvement in health facilities, progress in medical field, access to nutritious food leads to an increase in average life expectancy. In most of the developing countries, life expectancy is still less. But with socio-economic development, it is increasing.

Use your brain power !

➢ Is there a relationship between increase in life expectancy and growth of population? If yes, how?

Literacy Rate :

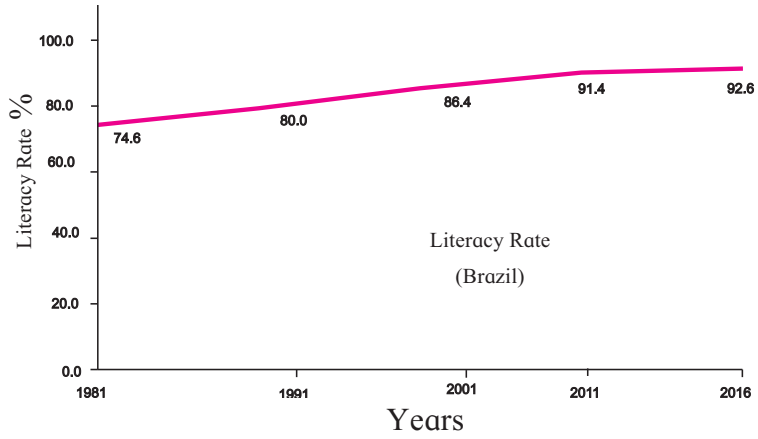

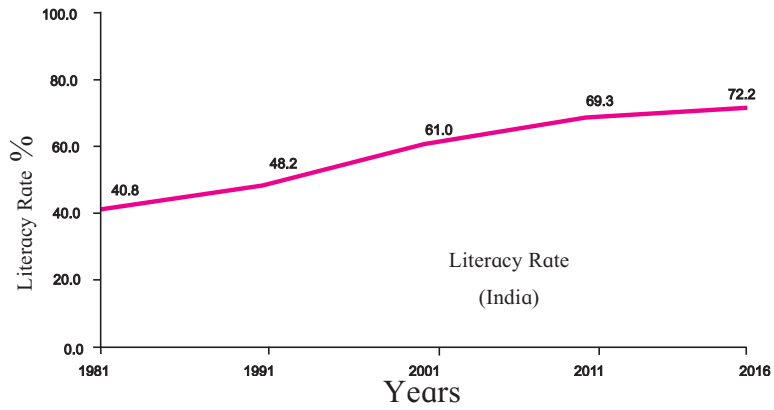

Figure 6.7

Colours of Both

From Fig 6.3 to 6.7, various aspects of population composition are given. Study the graphs, discuss and answer the following questions.

- Which country has a higher sex ratio?
- Which country has a higher literacy rate?
- Which country is growing at a faster rate?
- Which country's population has a higher life expectancy?
- Which country has a higher proportion of the old age people?

Think about it.

Considering the above discussion, what should be done so that our manpower is utilized properly, sex ratio improves and population growth is controlled? Write two to three sentences on each.

Try this.

Write a similar conversation using the graphs in Figure 6.7 based on the earlier conversations.

Use your brain power !

- If the proportion of dependent age groups increases in the composition of population, how will it affect the economy of a country?

Give it a try.

- Study the indices of density maps of both the countries. What difference do you find? What conclusions can you draw?

Do you know ?

Census of India conducts enumeration of population every ten years. Similarly, in Brazil, IBGE i.e. Brazilian Institute of Geography and Statistics, carries out census every ten years. The first census survey of both the countries was carried out in 1872.

In India, Census is conducted at the start of the decade. (1961, 1971, ...)

In Brazil, Census is conducted at the end of the decade. (1960, 1970, ...)

Exercise

Q 1. Are the following sentences right or wrong? Correct the wrong ones.

(a) Literacy Rate is higher in Brazil than India.

(b) In Brazil, people prefer living in the south east as compated to the north east.

(c) The life expectancy of Indians is decreasing.

(d) The north-western part of India is densely populated.

(e) The western part of Brazil is densely populated.

Q 2. Answer the questions as per the instructions :

(a) Arrange the following states of India in descending order of their population.

Himachal Pradesh, Uttar Pradesh, Arunachal Pradesh, Madhya Pradesh, Andhra Pradesh

(b) Arrange the states of Brazil in ascending order of their population : Amazonas, Rio de Janeiro, Alaguas, Sao Paulo, Parana

(c) Classify the factors affecting the distribution of population into favourable and unfavourable.

Nearness to sea, lack of roads, temperate climate, lack of industries, new cities and towns, tropical moist forests, minerals, semi-arid climate, cultivable land.

Q 3. Answer the following questions:

(a) Explain the similarities and differences between the population distribution in Brazil and India.

(b) Giving examples, correlate climate and population distribution.

Q 4. Give geographical reasons:

(a) Population is an important resource.

(b) Brazil's population density is very less.

(c) India's population density is high.

(d) The density of population is sparse in Amazon basin.

(e) Population density is high in the Ganga plains.

Q 5.

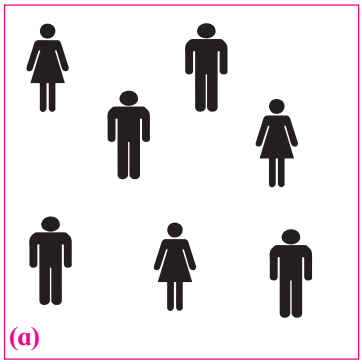

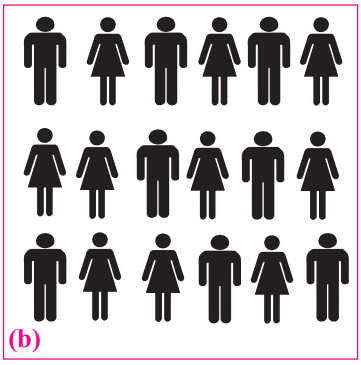

(A) Compare and classify the population densities shown in the squares 'a' and 'b' representing 1 sq.km of area.

(B) If in figure B, one sign = 100, then what will be the sex ratio?

Q 6. Comment upon the population density of fig. 6.1 (b).

Activity :

Obtain the talukawise data of your district's population and show it with the help of a dot map.

***

SRQBDZ